Name: _____ Date: _____

Cross out the items below to help you find the difference. Write the answer in each line.

a.

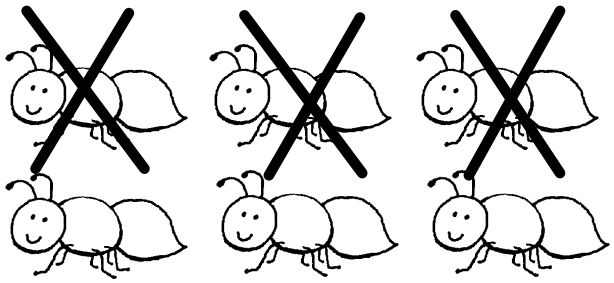

6 - 3 = __

b.

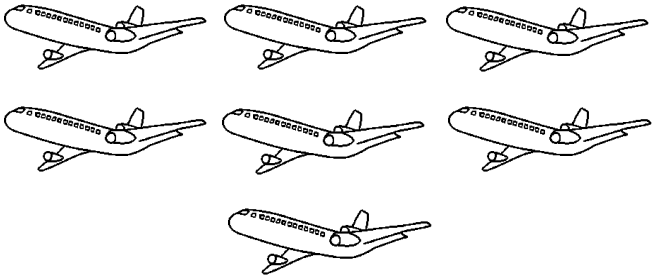

7 - 2 = __

c.

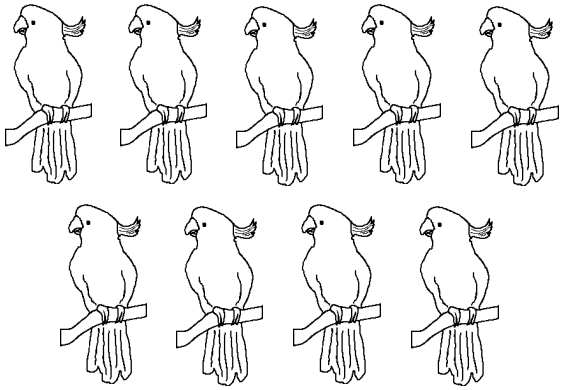

9 - 4 = __

d.

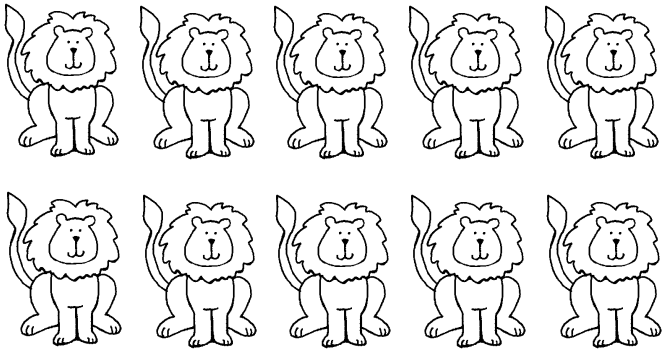

10 - 5 = __